Pg no.:) 51 Sub:) Math

Ch:) 6 Class:) I

(vii) 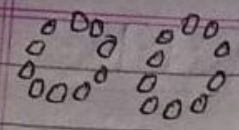 + 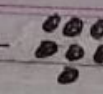 [Tens] [Ones] 2tens and 7ones = 27 or Twenty-seven

(viii) 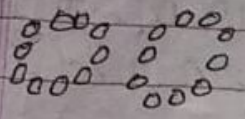 + 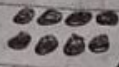 [Tens] [ones] 2tens and 8 ones = 28 or Twenty-eight

(xi) 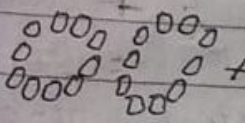 + 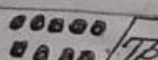 [Tens] [ones] 2tens and 9 ones = 29 or Twenty-nine

Pg no. = 52

* Now, draw beads to show the numbers.

(i) 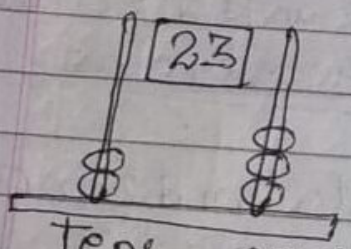


(ii) 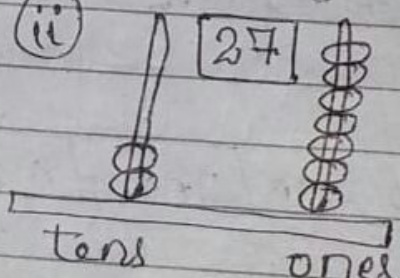


(iii) 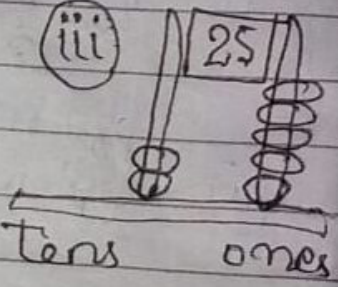


* Now, one more than 29 is 30.

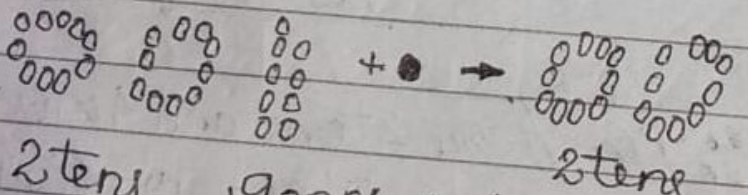


→ 3tens + ones = 30 or Thirty

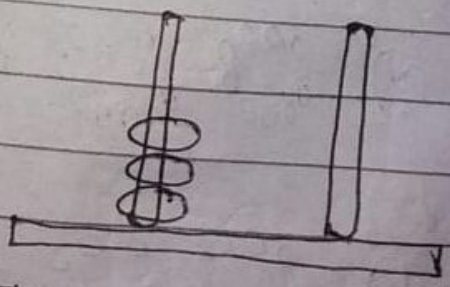


P.T.O