Sub => Math class => II
Pg no. = 66 Ch => 7

ii)

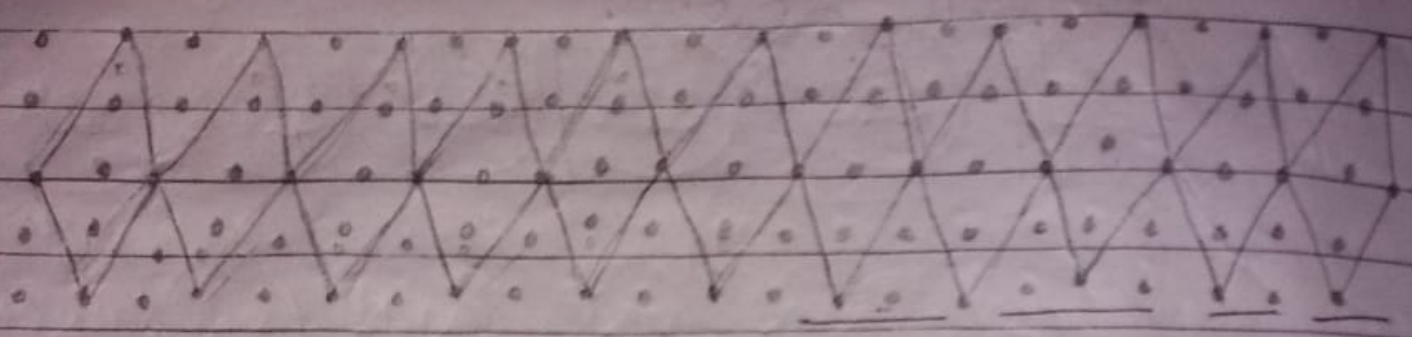

• TYES OF PATTERS •

=> Repeating patterns: A repeating pattern is the one in which a figure or a set of figures gets repeated.

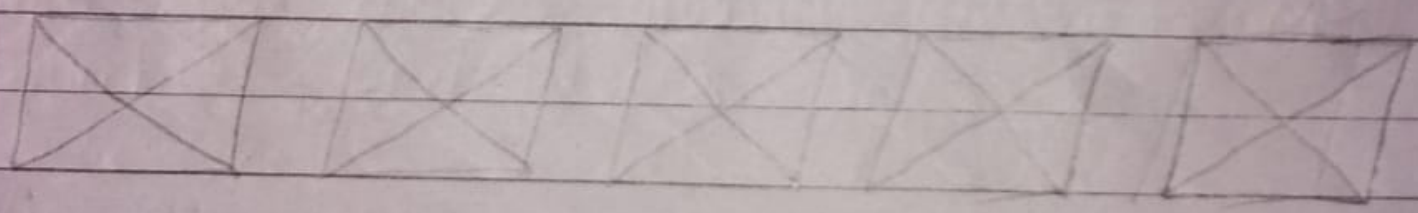

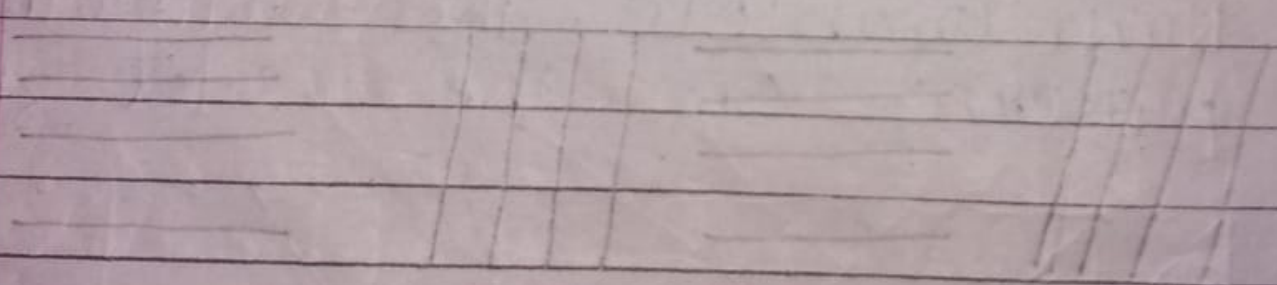

for example:-

Complete the following repeating patterns. (Pg no. 67)